Notebook File Edit View Insert Format Draw Window Help (100%) Sun 5:27 PM

Untitled 3

Groups

Group1

Dec 13-3:02 AM

7

How many children ate the most cupcakes?

Multiple choice

A 40

B 60

C 80

D 100

No. of children	Chocolate Cookies
20	
40	
60	
80	
KEY	= 20 Chocolate Cookies